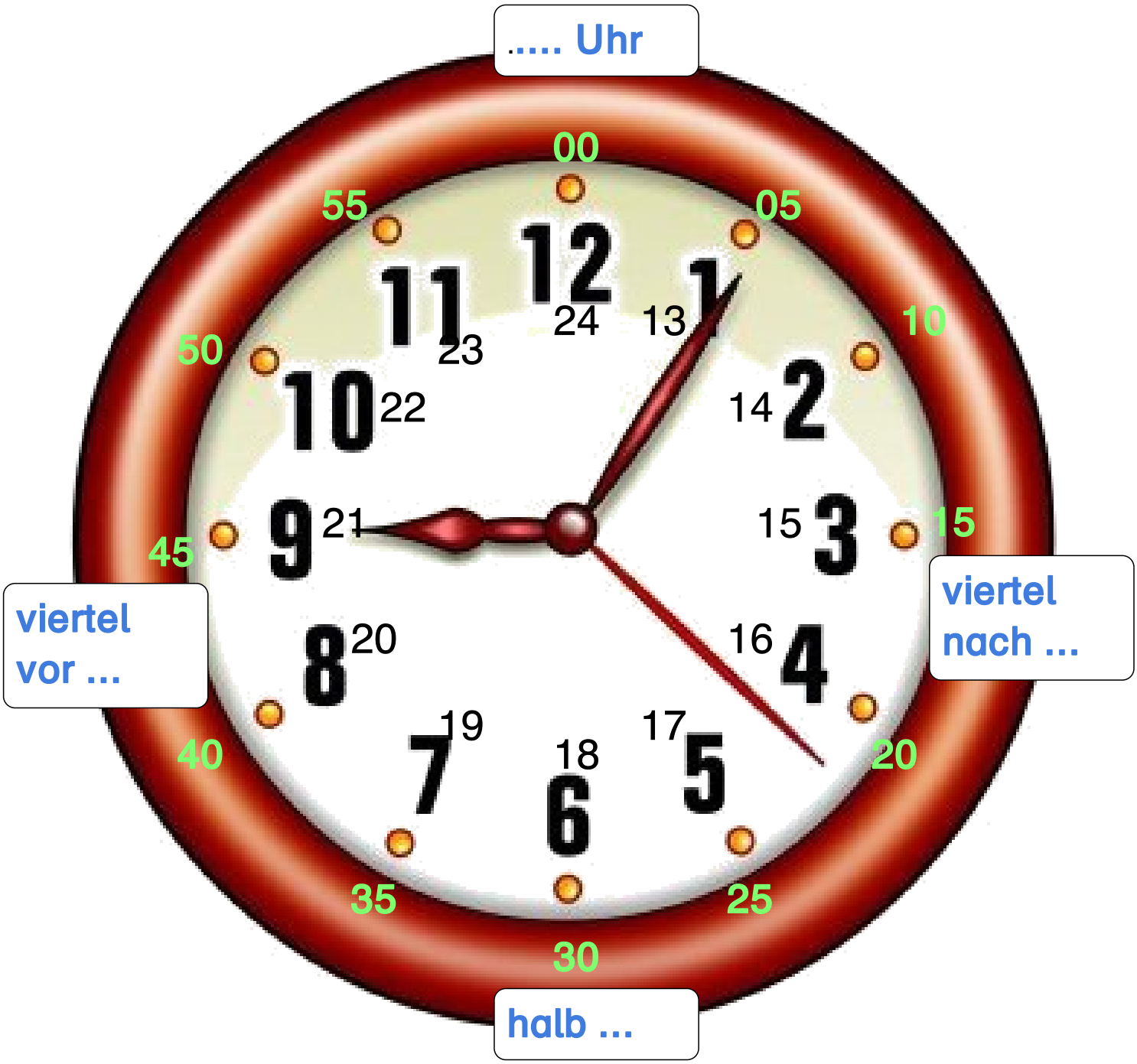

Eine Uhr hat 2 oder 3 Zeiger.
Der kleine, dicke Zeiger zeigt die Stunden an.
Der große, dünne Zeiger zeigt die Minuten an.
Manchmal gibt es auch noch einen ganz dünnen Sekundenzeiger.

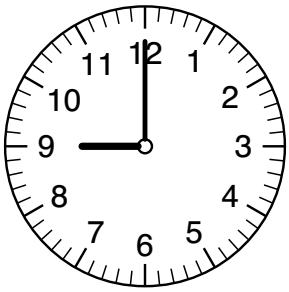

_____ Uhr

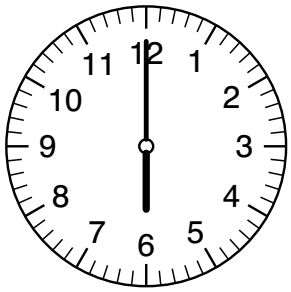

_____ Uhr

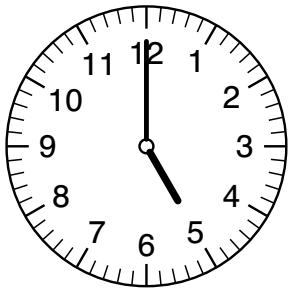

_____ Uhr

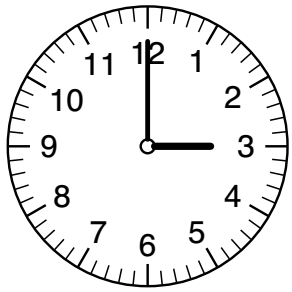

_____ Uhr

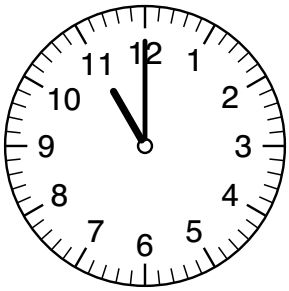

_____ Uhr

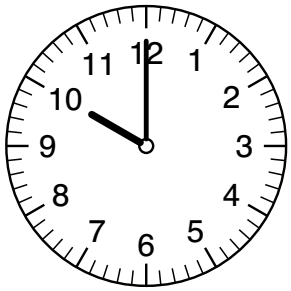

_____ Uhr

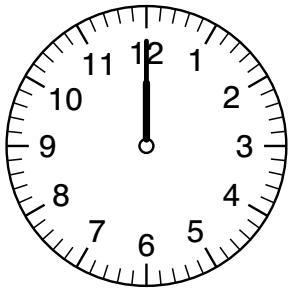

_____ Uhr

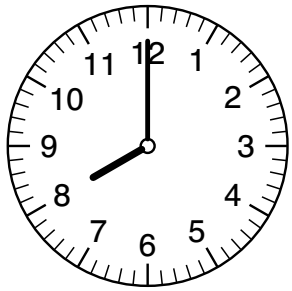

_____ Uhr

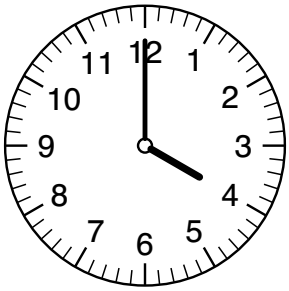

_____ Uhr

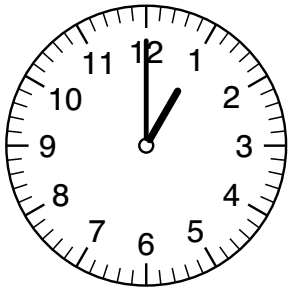

_____ Uhr

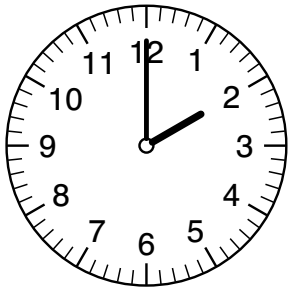

_____ Uhr

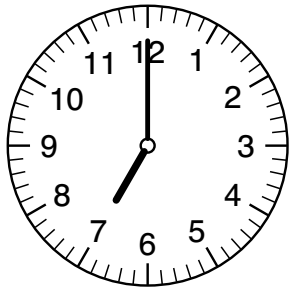

_____ Uhr

Wenn der große Zeiger auf 12 steht, ist es genau ... Uhr.

Der kleine Zeiger zeigt uns an, welche Stunde gerade ist.

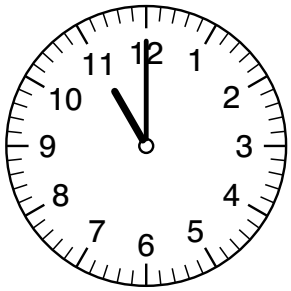

11 Uhr	11:00 Uhr

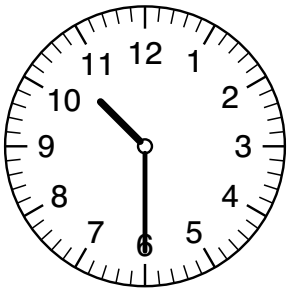

_____ Uhr

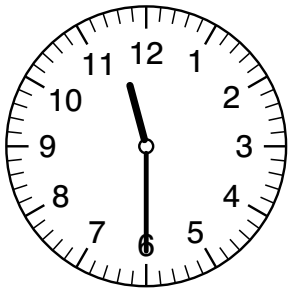

_____ Uhr

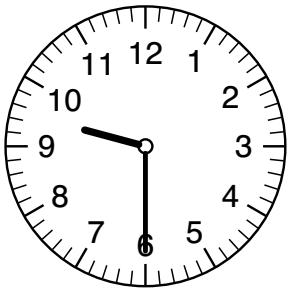

_____ Uhr

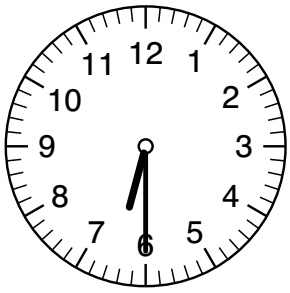

_____ Uhr

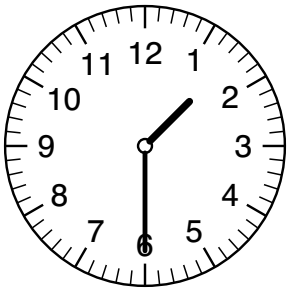

_____ Uhr

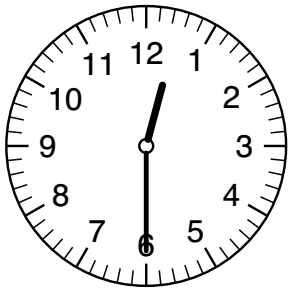

_____ Uhr

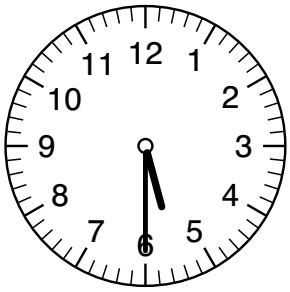

_____ Uhr

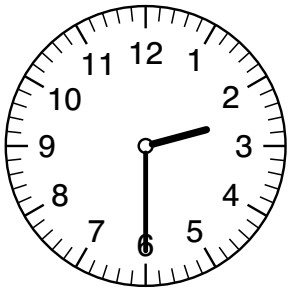

_____ Uhr

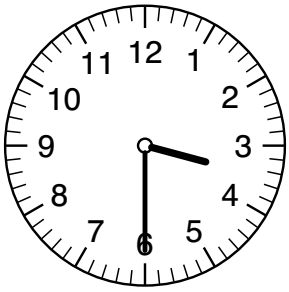

_____ Uhr

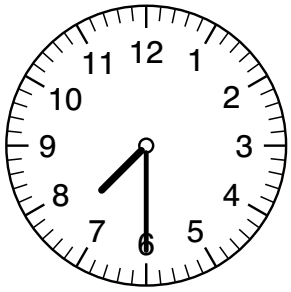

_____ Uhr

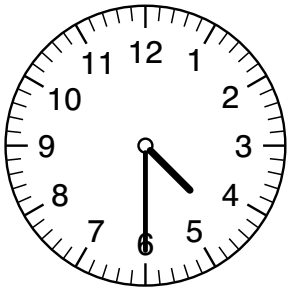

_____ Uhr

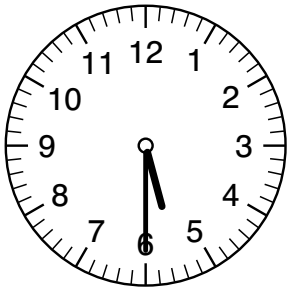

_____ Uhr

Wenn der große Zeiger auf 6 steht, ist es die halbe Stunde erreicht

Der kleine Zeiger zeigt uns an, zu welcher Stunde er als nächstes kommt oder was gerade vorbei ist.

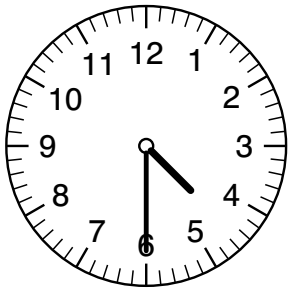

halb 5	4:30 Uhr

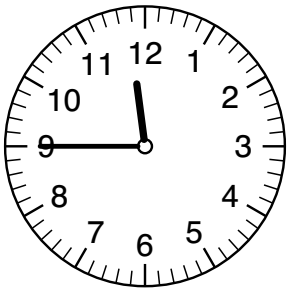

_____ Uhr

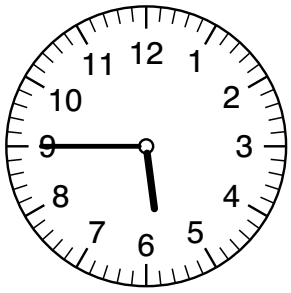

_____ Uhr

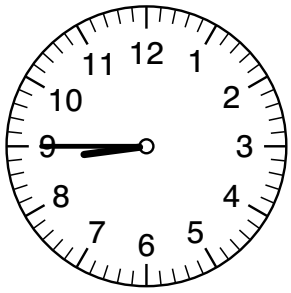

_____ Uhr

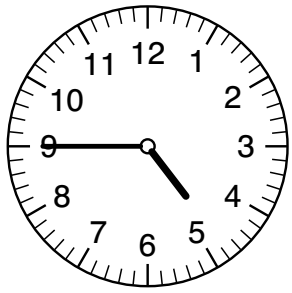

_____ Uhr

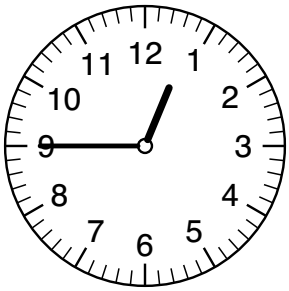

_____ Uhr

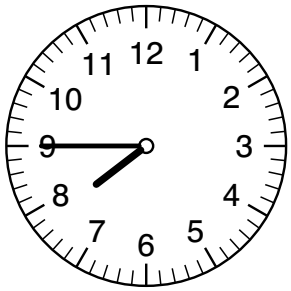

_____ Uhr

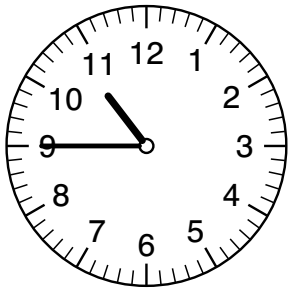

_____ Uhr

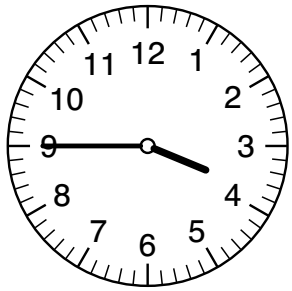

_____ Uhr

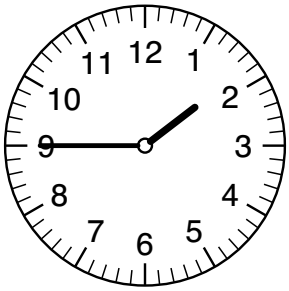

_____ Uhr

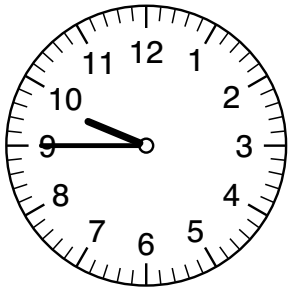

_____ Uhr

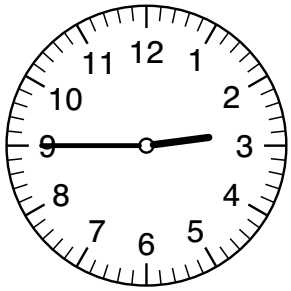

_____ Uhr

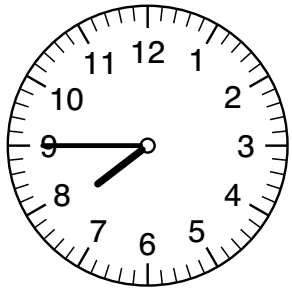

_____ Uhr

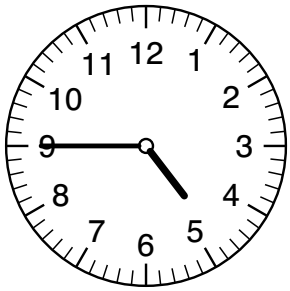

Wenn der große Zeiger auf 9 steht, ist es viertel vor der Stunde.
Der kleine Zeiger zeigt uns an, zu welcher Stunde er als nächstes kommt.

viertel vor 5

4:45 Uhr

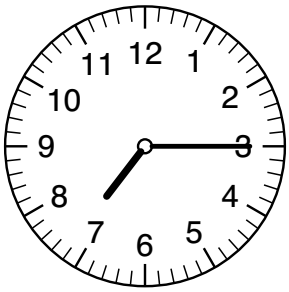

_____ Uhr

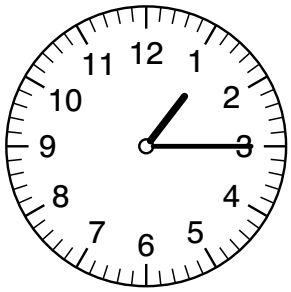

_____ Uhr

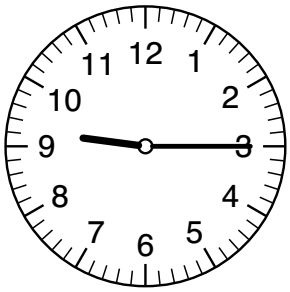

_____ Uhr

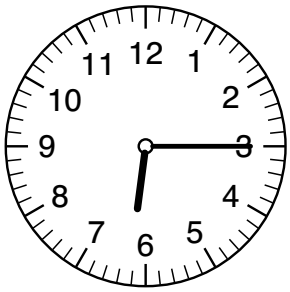

_____ Uhr

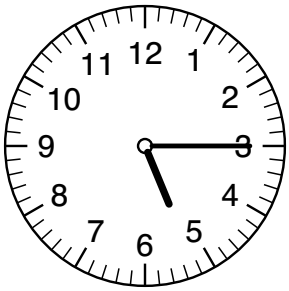

_____ Uhr

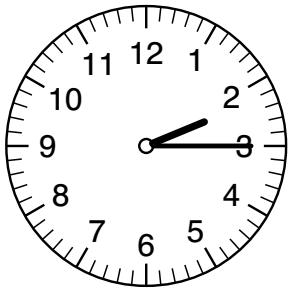

_____ Uhr

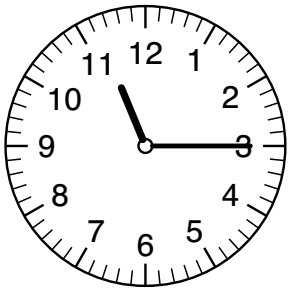

_____ Uhr

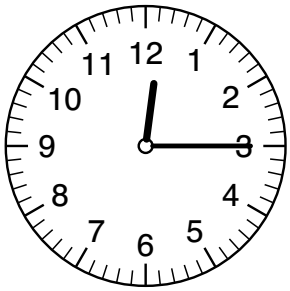

_____ Uhr

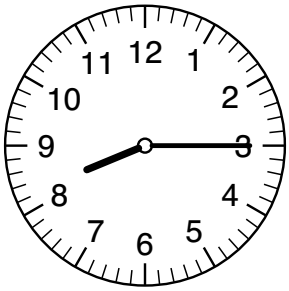

_____ Uhr

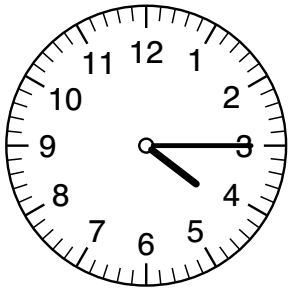

_____ Uhr

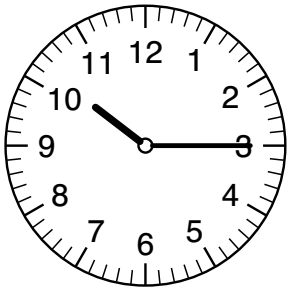

_____ Uhr

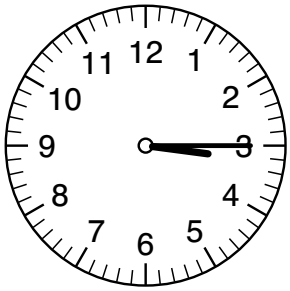

_____ Uhr

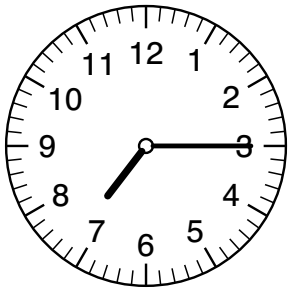

Wenn der große Zeiger auf 3 steht, ist es viertel nach der Stunde.
Der kleine Zeiger zeigt uns an, welche Stunde gerade vorbei ist.

viertel nach 7	7:15 Uhr

Der große Zeiger zeigt die Stunde an.
Der kleine Zeiger zeigt die Minuten an.
Bei den Minuten hilft dir auch die Beschriftung der großen Uhr auf der ersten Seite!

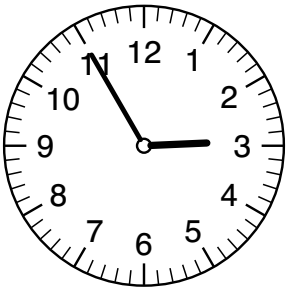

2:55 Uhr

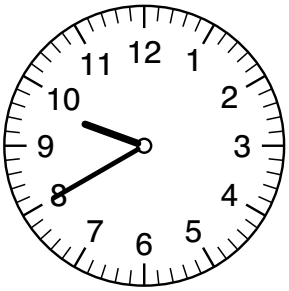

9:40 Uhr

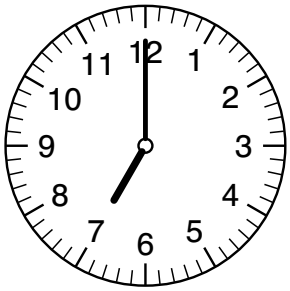

_____ Uhr

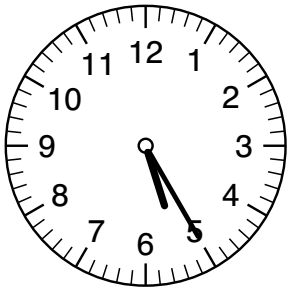

_____ Uhr

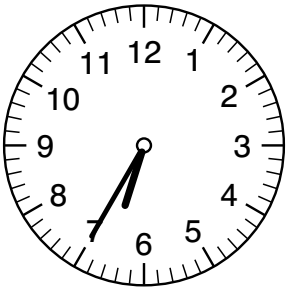

_____ Uhr

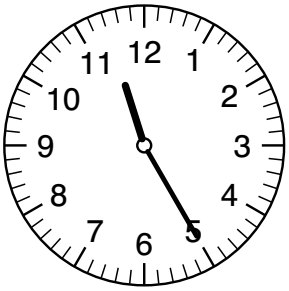

_____ Uhr

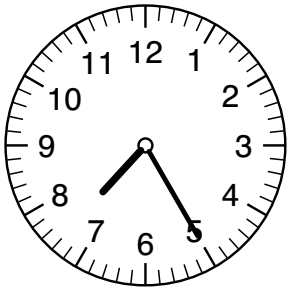

_____ Uhr

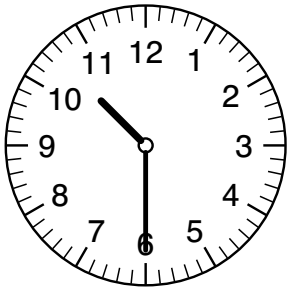

_____ Uhr

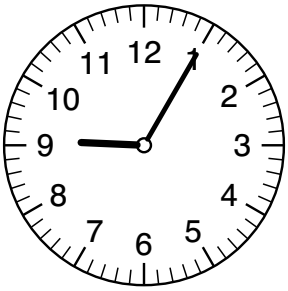

_____ Uhr

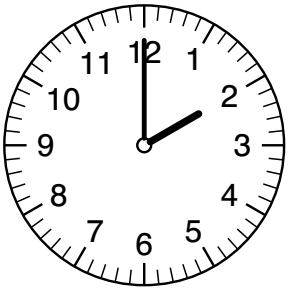

_____ Uhr

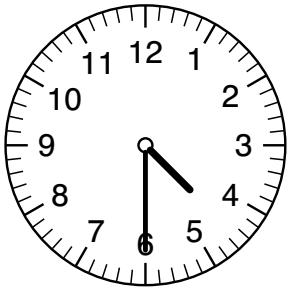

_____ Uhr

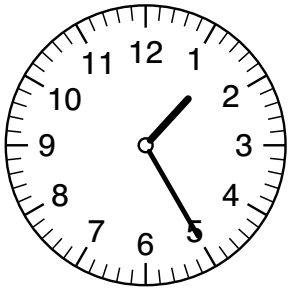

_____ Uhr

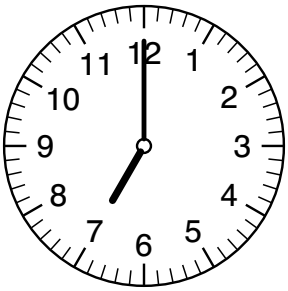

_____ Uhr

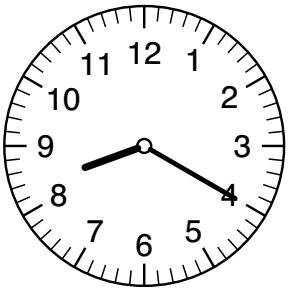

_____ Uhr

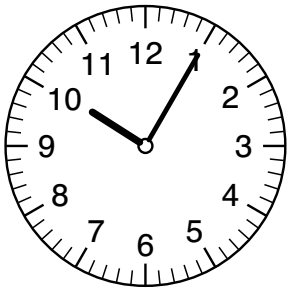

_____ Uhr

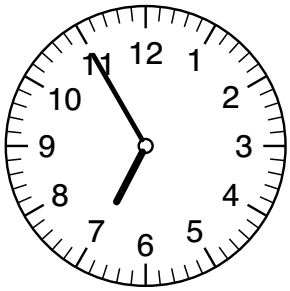

_____ Uhr

Der große Zeiger zeigt die Stunde an.
Der kleine Zeiger zeigt die Minuten an.
Bei den Minuten hilft dir auch die Beschriftung der großen Uhr auf der ersten Seite!

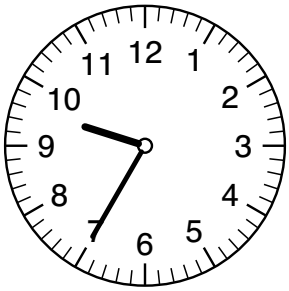

_____ Uhr

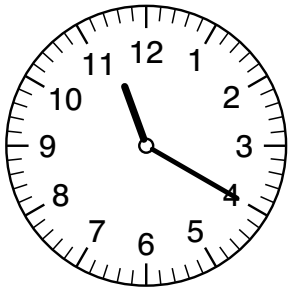

_____ Uhr

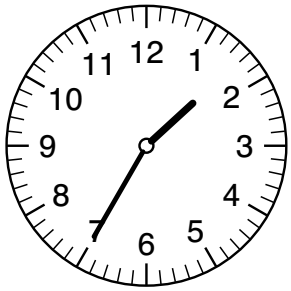

_____ Uhr

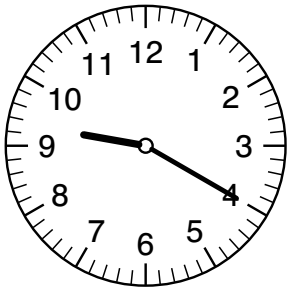

_____ Uhr

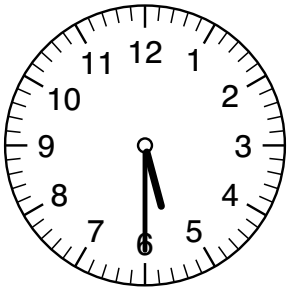

_____ Uhr

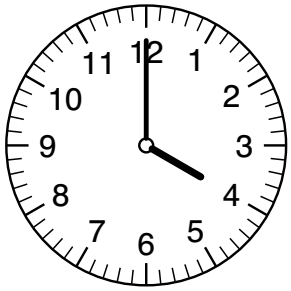

_____ Uhr

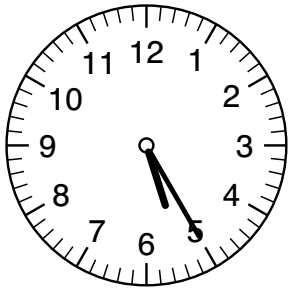

_____ Uhr

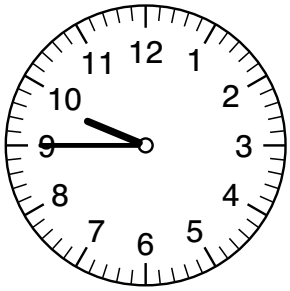

_____ Uhr

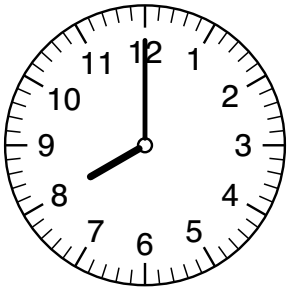

_____ Uhr

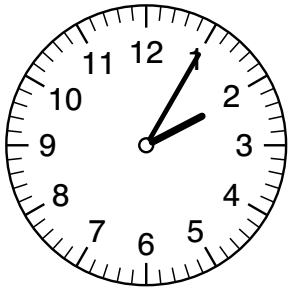

_____ Uhr

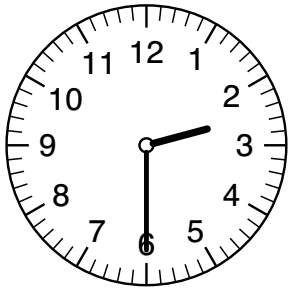

_____ Uhr

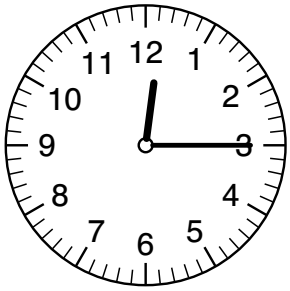

_____ Uhr

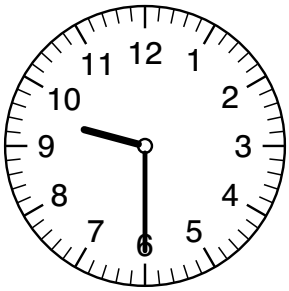

_____ Uhr

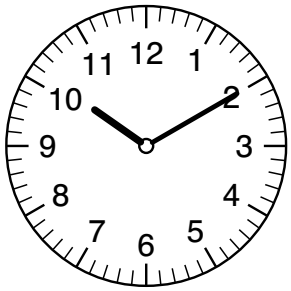

_____ Uhr

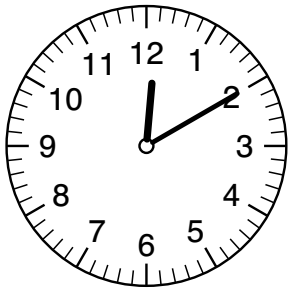

_____ Uhr

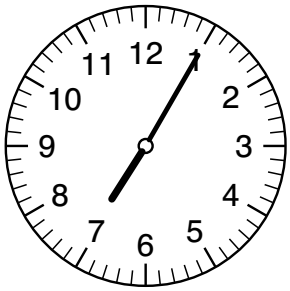

_____ Uhr

Der große Zeiger zeigt die Stunde an.
Der kleine Zeiger zeigt die Minuten an.
Bei den Minuten hilft dir auch die Beschriftung der großen Uhr auf der ersten Seite!

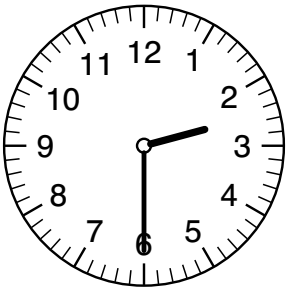

_____ Uhr

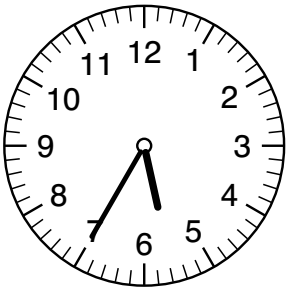

_____ Uhr

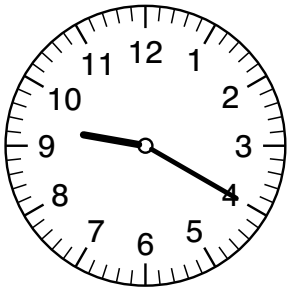

_____ Uhr

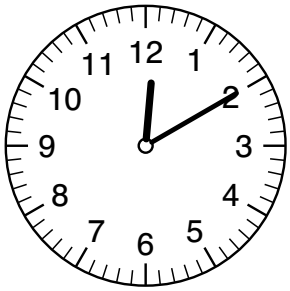

_____ Uhr

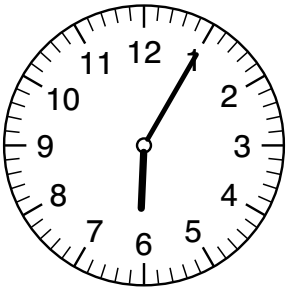

_____ Uhr

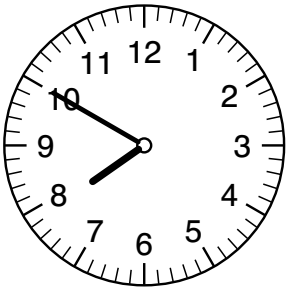

_____ Uhr

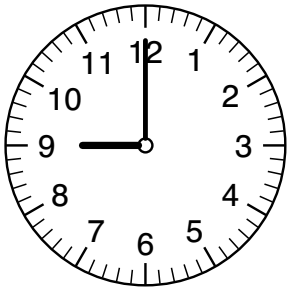

_____ Uhr

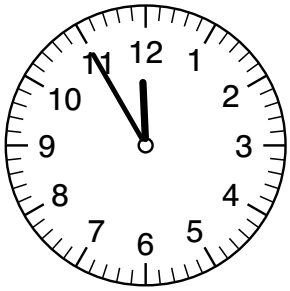

_____ Uhr

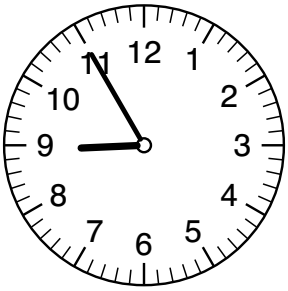

_____ Uhr

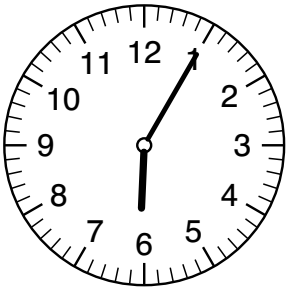

_____ Uhr

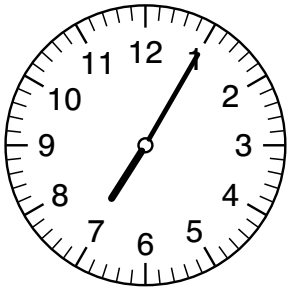

_____ Uhr

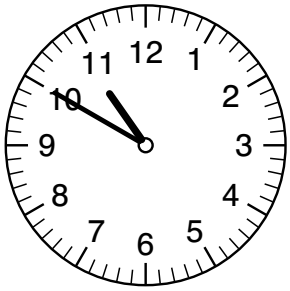

_____ Uhr

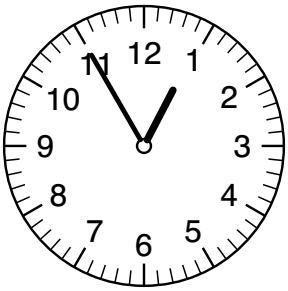

_____ Uhr

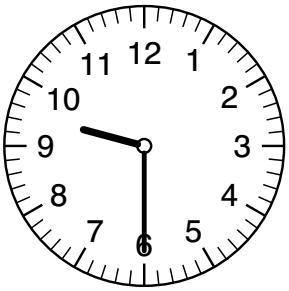

_____ Uhr

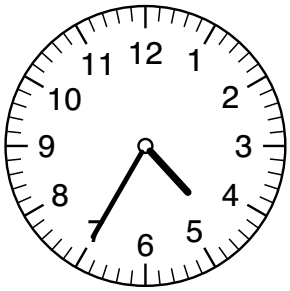

_____ Uhr

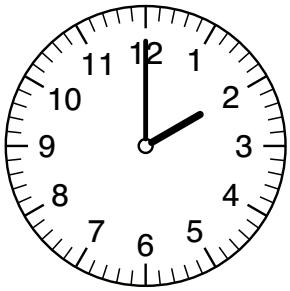

_____ Uhr

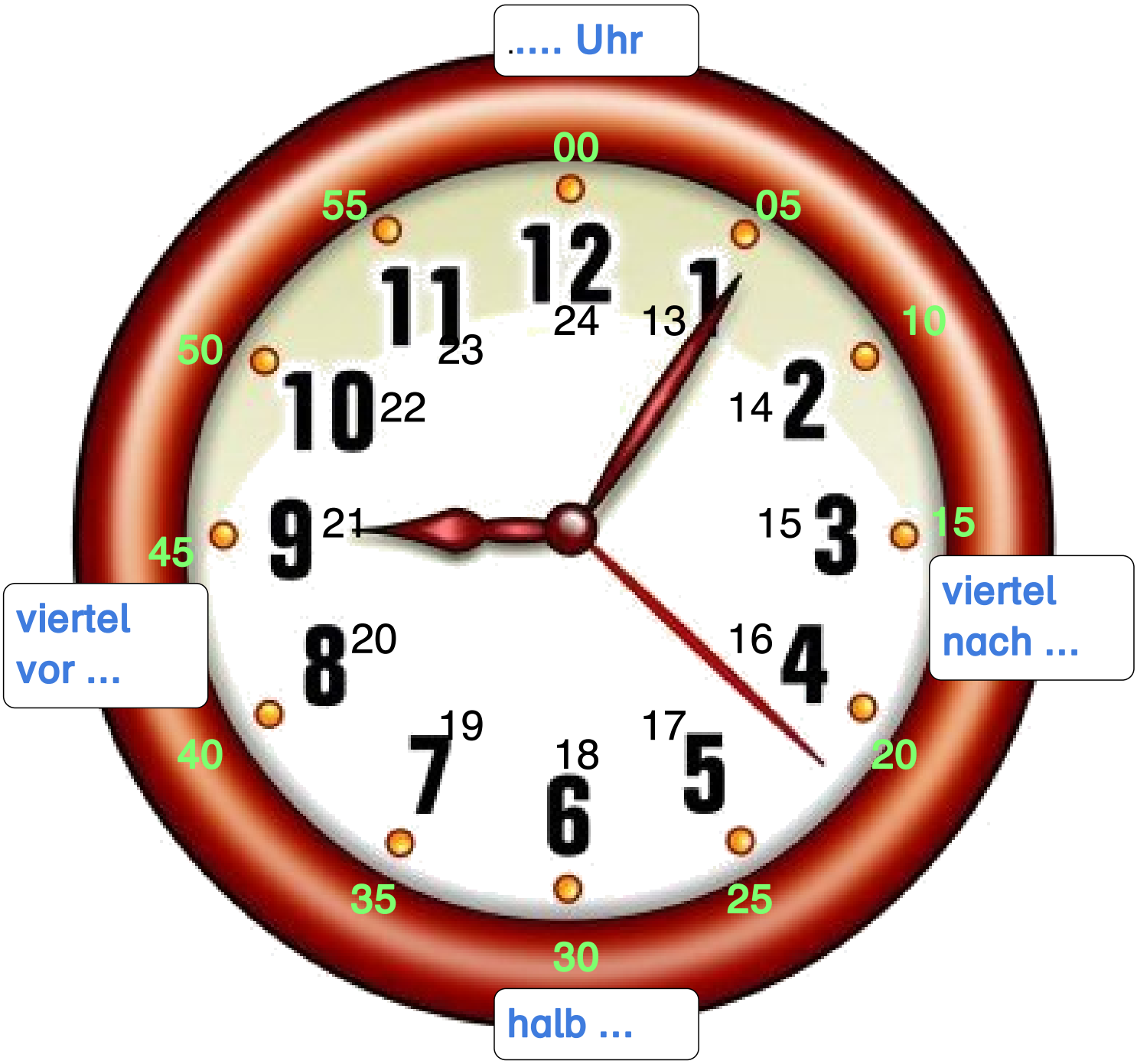

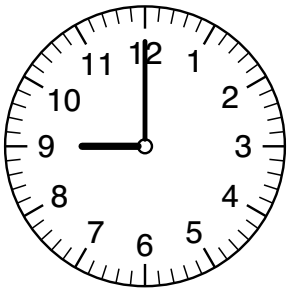

Eine Uhr hat 2 oder 3 Zeiger.
Der kleine, dicke Zeiger zeigt die Stunden an.
Der große, dünne Zeiger zeigt die Minuten an.
Manchmal gibt es auch noch einen ganz dünnen Sekundenzeiger.

9:

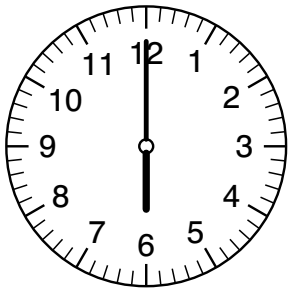

00 Uhr

18:

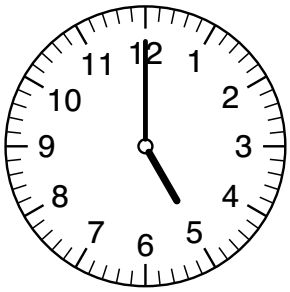

00 Uhr

17:

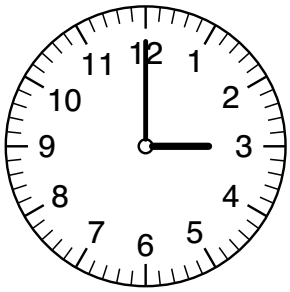

00 Uhr

15:

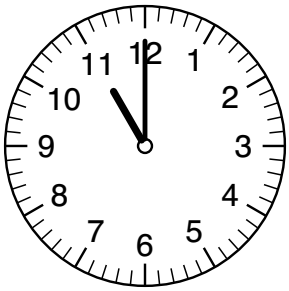

00 Uhr

23:

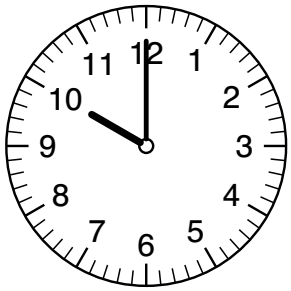

00 Uhr

22:

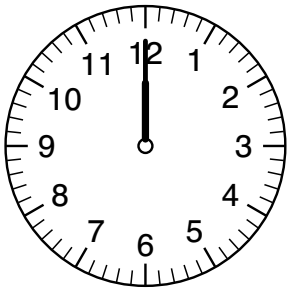

00 Uhr

0:

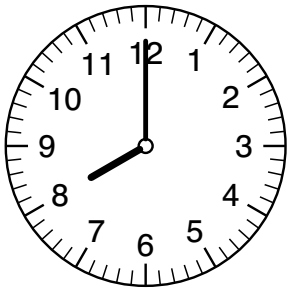

00 Uhr

20:

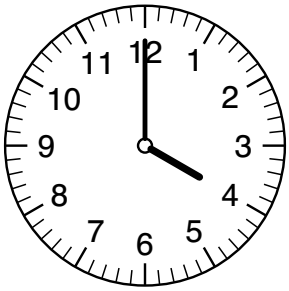

00 Uhr

4:

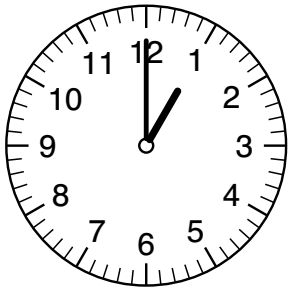

00 Uhr

1:

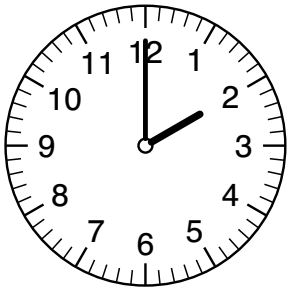

00 Uhr

14:

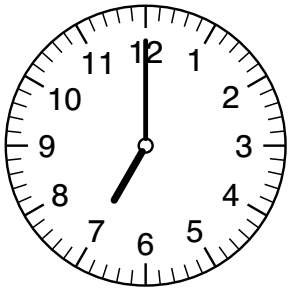

00 Uhr

19:00 Uhr

Wenn der große Zeiger auf 12 steht, ist es genau ... Uhr.

Der kleine Zeiger zeigt uns an, welche Stunde gerade ist.

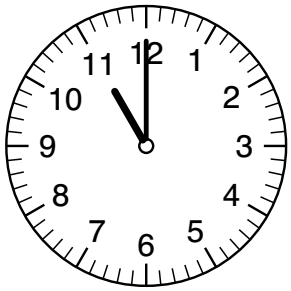

11 Uhr	11:00 Uhr

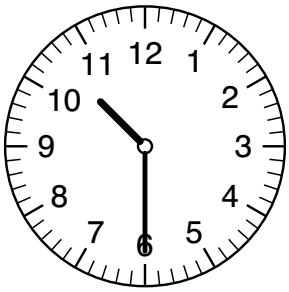

22:

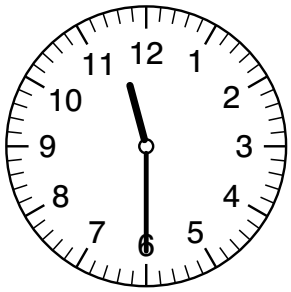

30 Uhr

11:

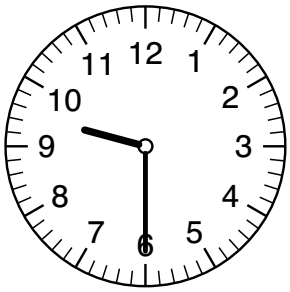

30 Uhr

21:

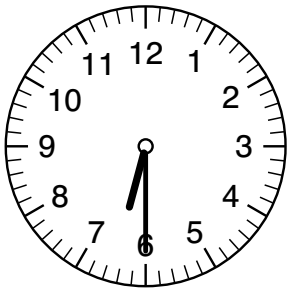

30 Uhr

6:

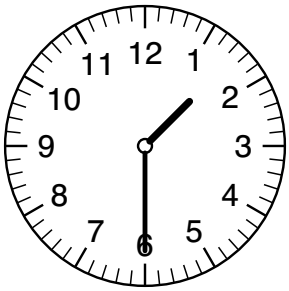

30 Uhr

13:

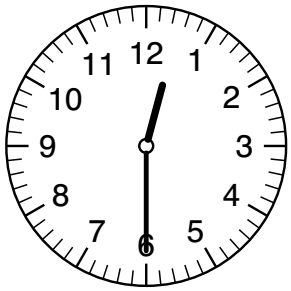

30 Uhr

0:

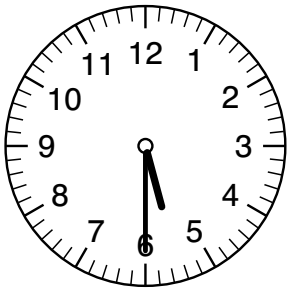

30 Uhr

17:

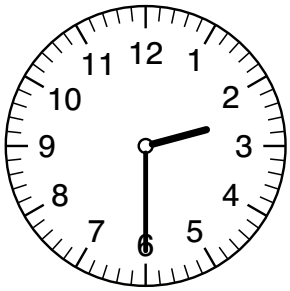

30 Uhr

14:

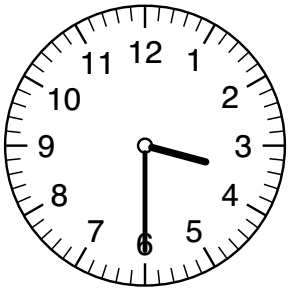

30 Uhr

15:

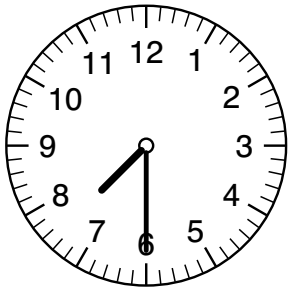

30 Uhr

19:

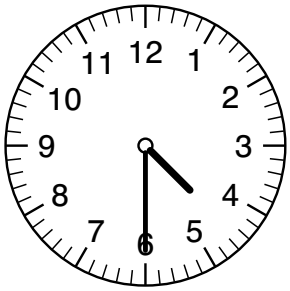

30 Uhr

16:

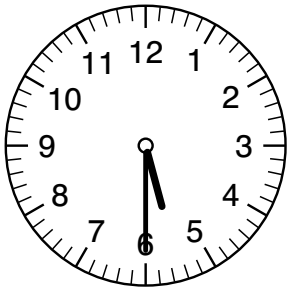

30 Uhr

5:30 Uhr

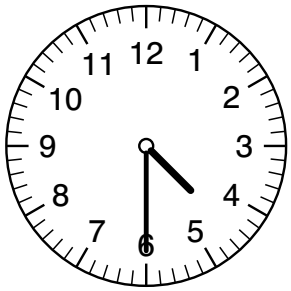

Wenn der große Zeiger auf 6 steht, ist es die halbe Stunde erreicht

Der kleine Zeiger zeigt uns an, zu welcher Stunde er als nächstes kommt oder was gerade vorbei ist.

halb 5

4:

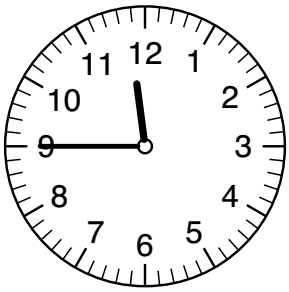

30 Uhr

11:

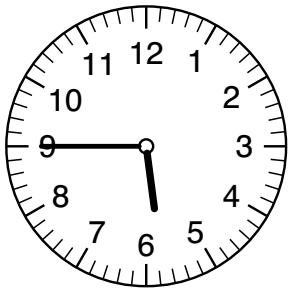

45 Uhr

17:

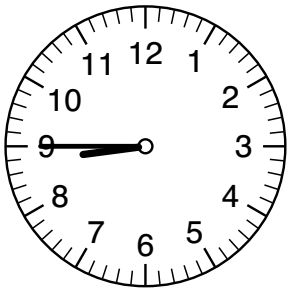

45 Uhr

8:

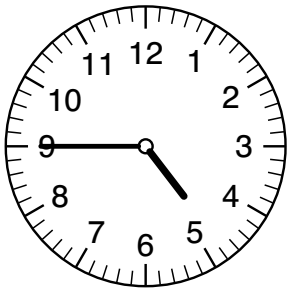

45 Uhr

16:

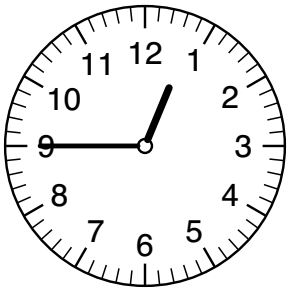

45 Uhr

12:

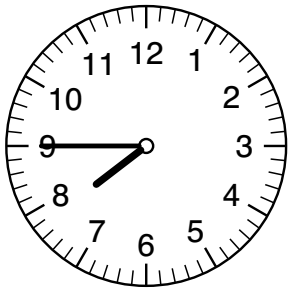

45 Uhr

19:

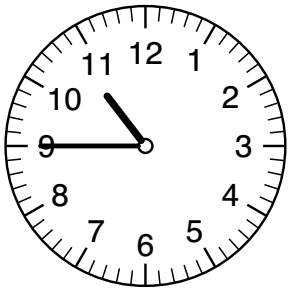

45 Uhr

10:

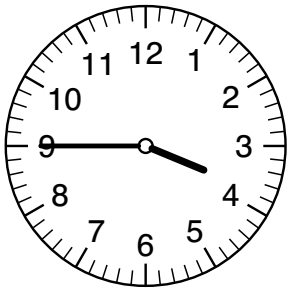

45 Uhr

3:

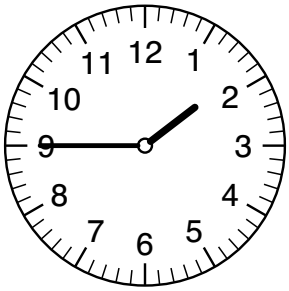

45 Uhr

13:

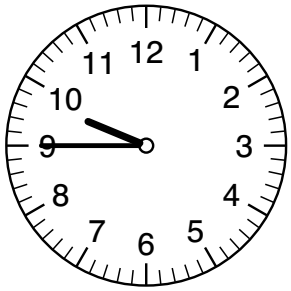

45 Uhr

21:

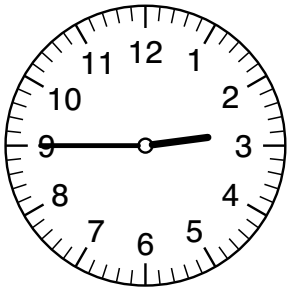

45 Uhr

14:

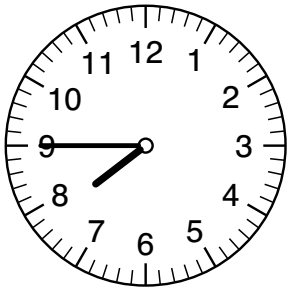

45 Uhr

7:45 Uhr

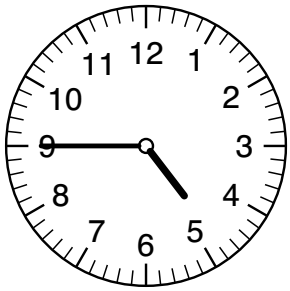

Wenn der große Zeiger auf 9 steht, ist es viertel vor der Stunde.
Der kleine Zeiger zeigt uns an, zu welcher Stunde er als nächstes kommt.

viertel vor 5

4:

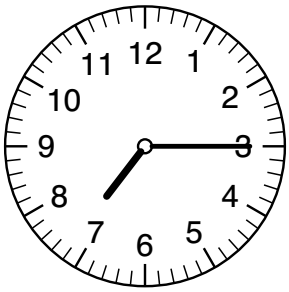

45 Uhr

7:

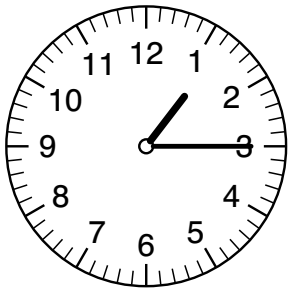

15 Uhr

1:

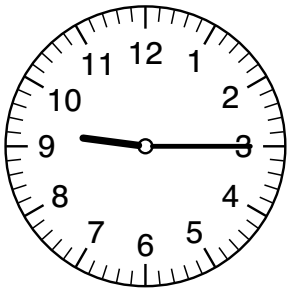

15 Uhr

21:15 Uhr

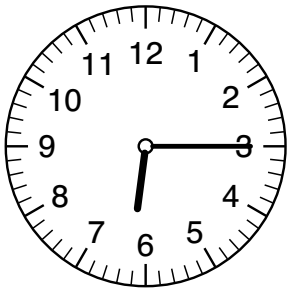

18:15 Uhr

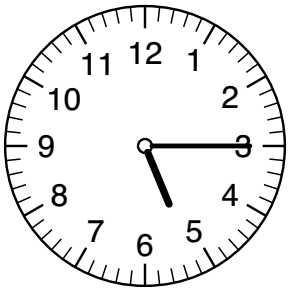

17:15 Uhr

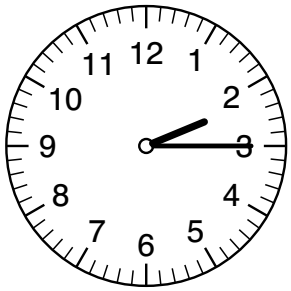

14:15 Uhr

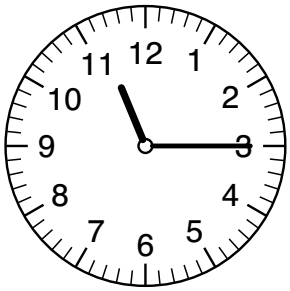

23:15 Uhr

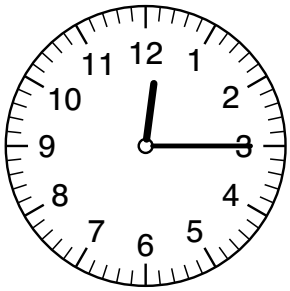

12:15 Uhr

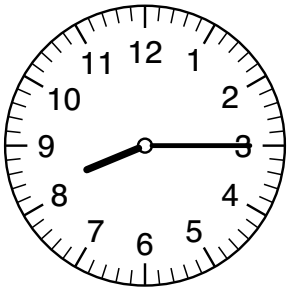

20:15 Uhr

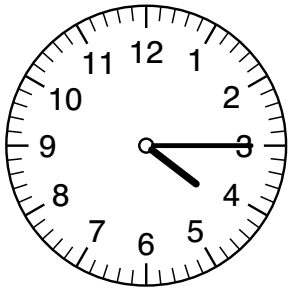

16:15 Uhr

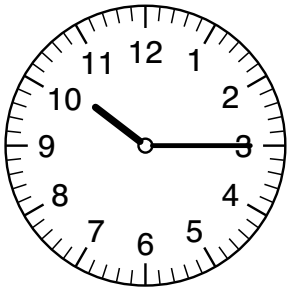

22:15 Uhr

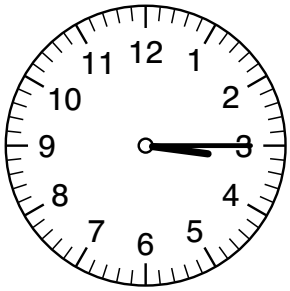

_____ Uhr

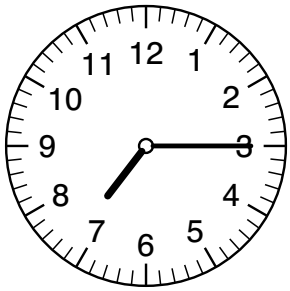

Wenn der große Zeiger auf 3 steht, ist es viertel nach der Stunde.
Der kleine Zeiger zeigt uns an, welche Stunde gerade vorbei ist.

viertel nach 7

7:15 Uhr

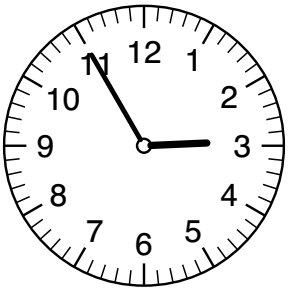

Der große Zeiger zeigt die Stunde an.
Der kleine Zeiger zeigt die Minuten an.
Bei den Minuten hilft dir auch die Beschriftung der großen Uhr auf der ersten Seite!

2:

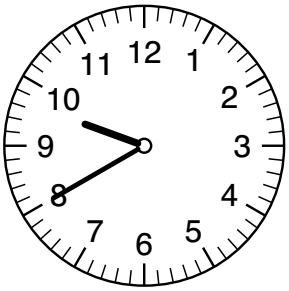

55 Uhr

9:

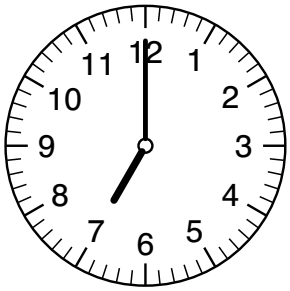

40 Uhr

7:

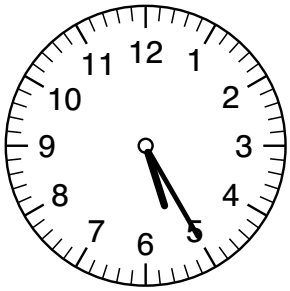

00 Uhr

5:

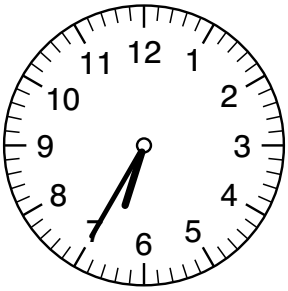

25 Uhr

6:

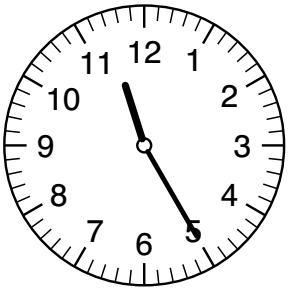

35 Uhr

11:

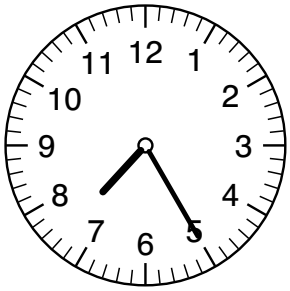

25 Uhr

7:

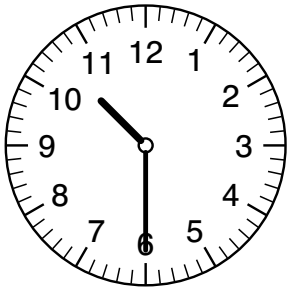

25 Uhr

22:

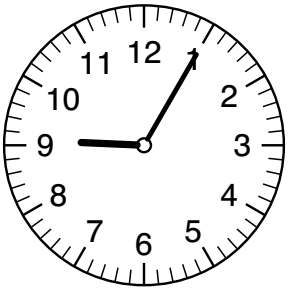

30 Uhr

21:

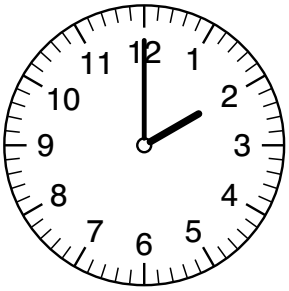

05 Uhr

2:

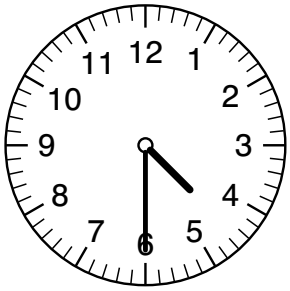

00 Uhr

16:

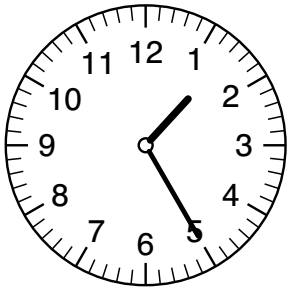

30 Uhr

1:

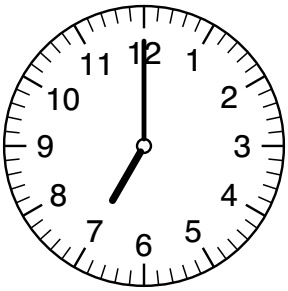

25 Uhr

7:

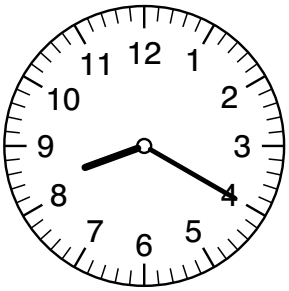

00 Uhr

20:20 Uhr

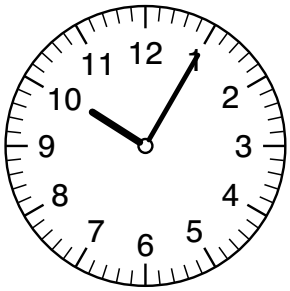

10:05 Uhr

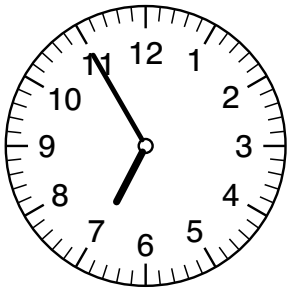

18:55 Uhr

Der große Zeiger zeigt die Stunde an.
Der kleine Zeiger zeigt die Minuten an.
Bei den Minuten hilft dir auch die Beschriftung der großen Uhr auf der ersten Seite!

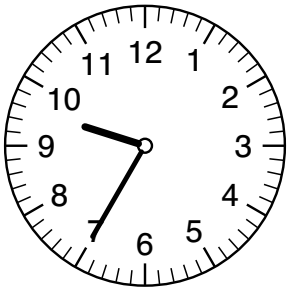

21:35 Uhr

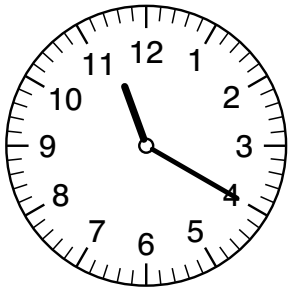

23:20 Uhr

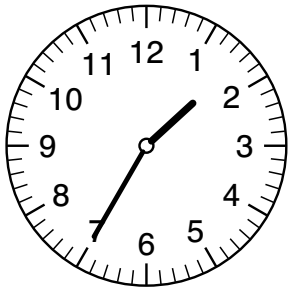

1:35 Uhr

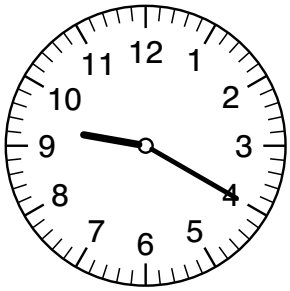

9:20 Uhr

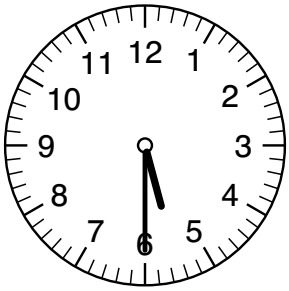

17:30 Uhr

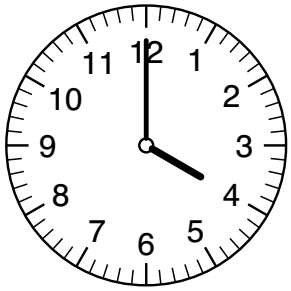

16:00 Uhr

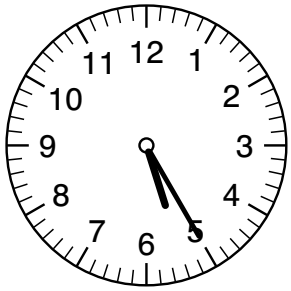

17:25 Uhr

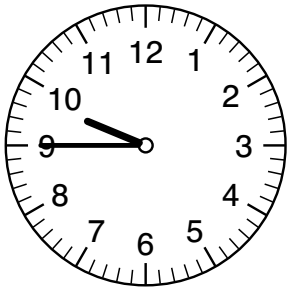

9:45 Uhr

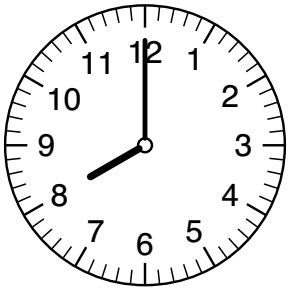

8:00 Uhr

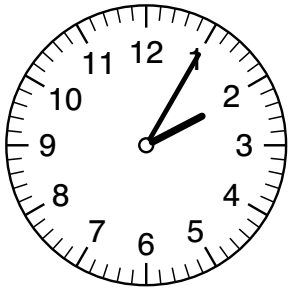

14:05 Uhr

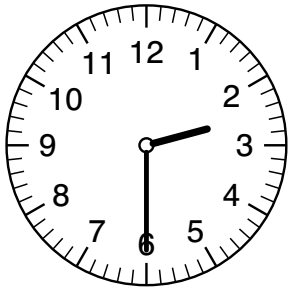

14:30 Uhr

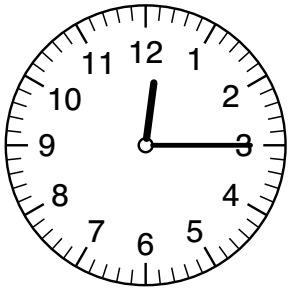

12:

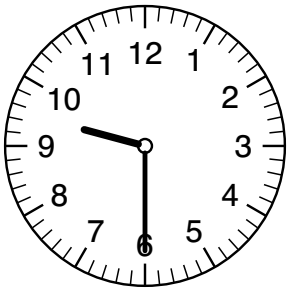

15 Uhr

21:

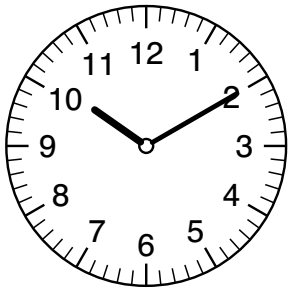

30 Uhr

22:

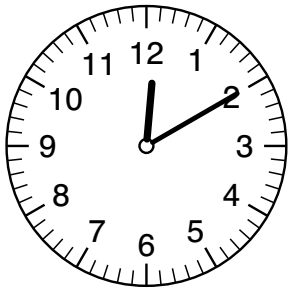

10 Uhr

12:

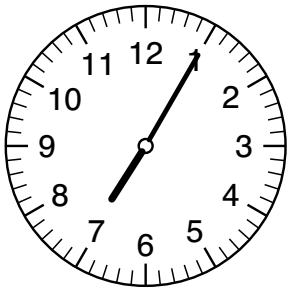

10 Uhr

19:05 Uhr

Der große Zeiger zeigt die Stunde an.
Der kleine Zeiger zeigt die Minuten an.
Bei den Minuten hilft dir auch die Beschriftung der großen Uhr auf der ersten Seite!

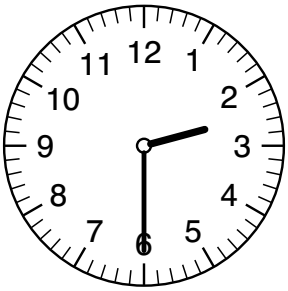

2:

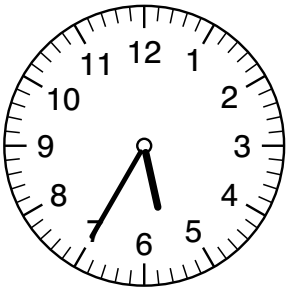

30 Uhr

17:

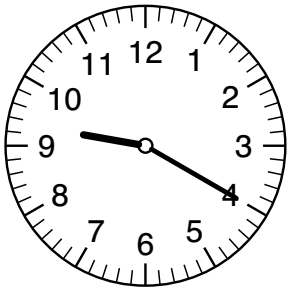

35 Uhr

9:

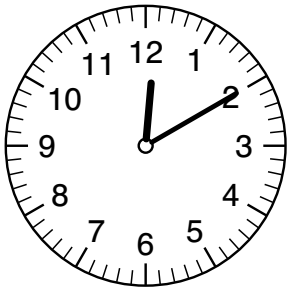

20 Uhr

12:

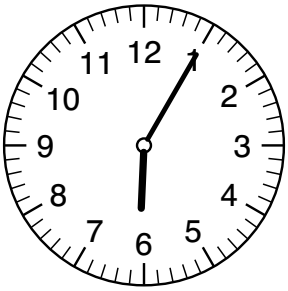

10 Uhr

6:

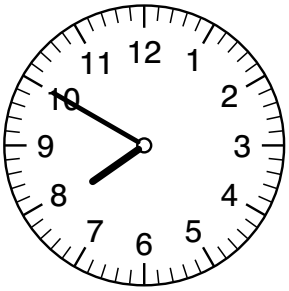

05 Uhr

7:

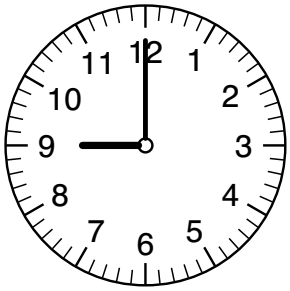

50 Uhr

9:

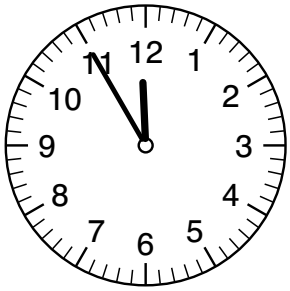

00 Uhr

23:

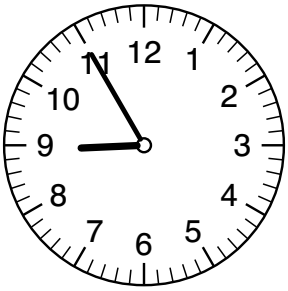

55 Uhr

20:

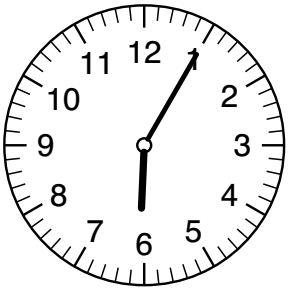

55 Uhr

18:

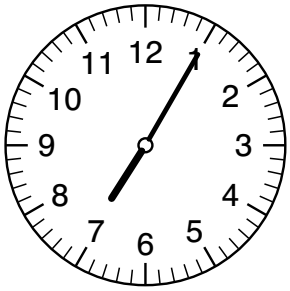

05 Uhr

7:

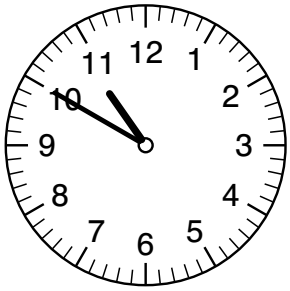

05 Uhr

22:

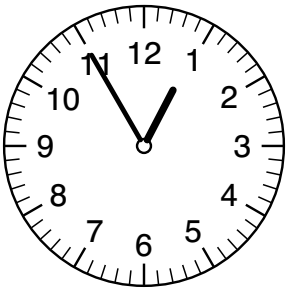

50 Uhr

0:

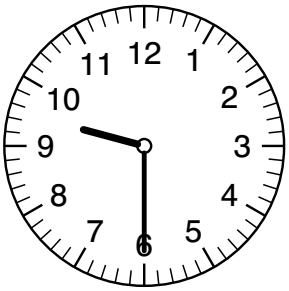

55 Uhr

9:

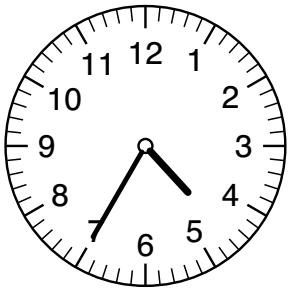

30 Uhr

16:

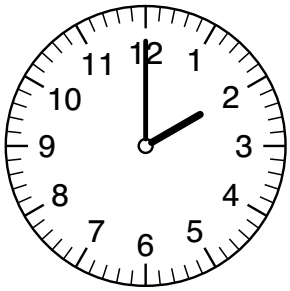

35 Uhr

14:00 Uhr