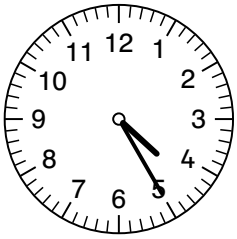

_____ Uhr

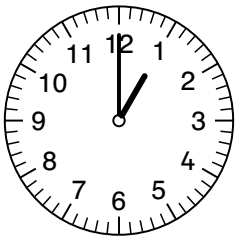

_____ Uhr

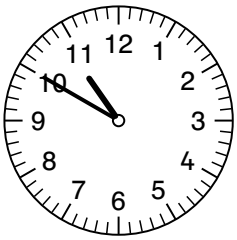

_____ Uhr

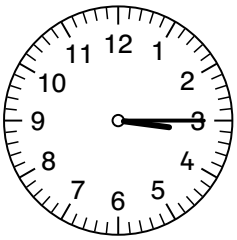

_____ Uhr

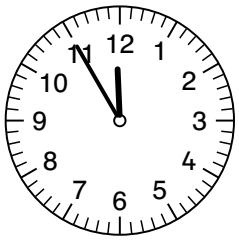

_____ Uhr

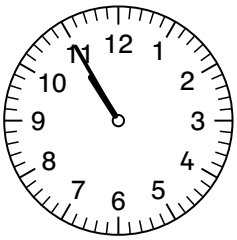

_____ Uhr

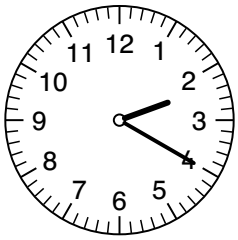

_____ Uhr

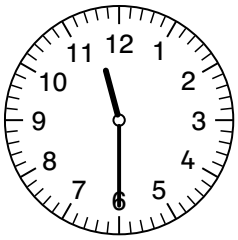

_____ Uhr

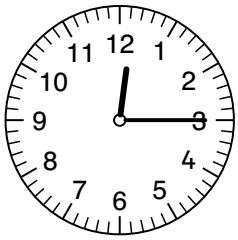

_____ Uhr

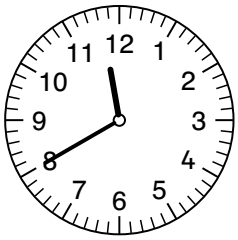

_____ Uhr

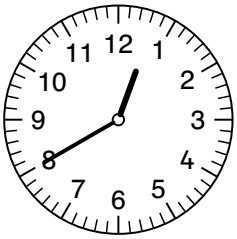

_____ Uhr

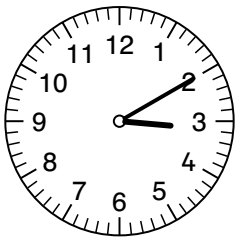

_____ Uhr

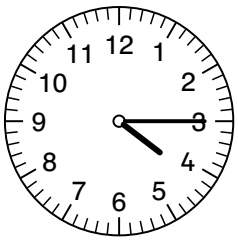

_____ Uhr

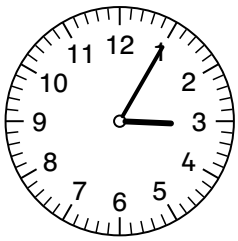

_____ Uhr

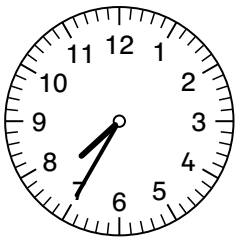

_____ Uhr

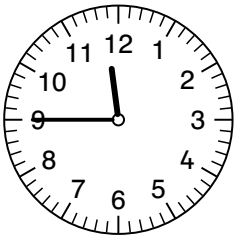

_____ Uhr

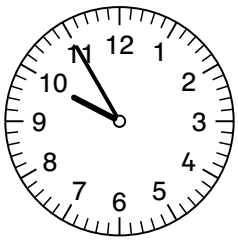

_____ Uhr

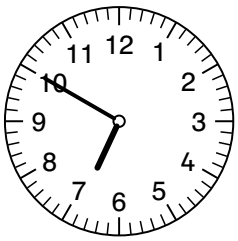

_____ Uhr

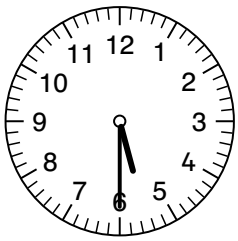

_____ Uhr

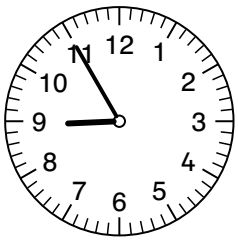

_____ Uhr

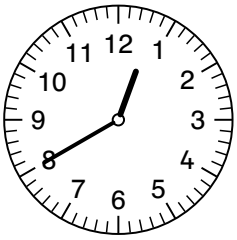

_____ Uhr

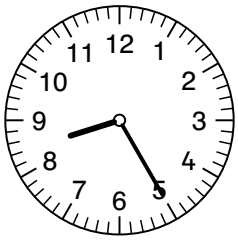

_____ Uhr

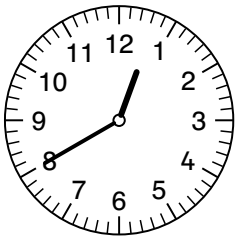

_____ Uhr

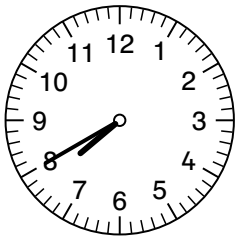

_____ Uhr

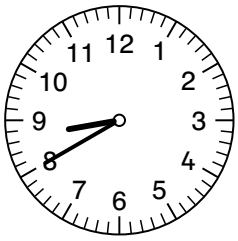

_____ Uhr

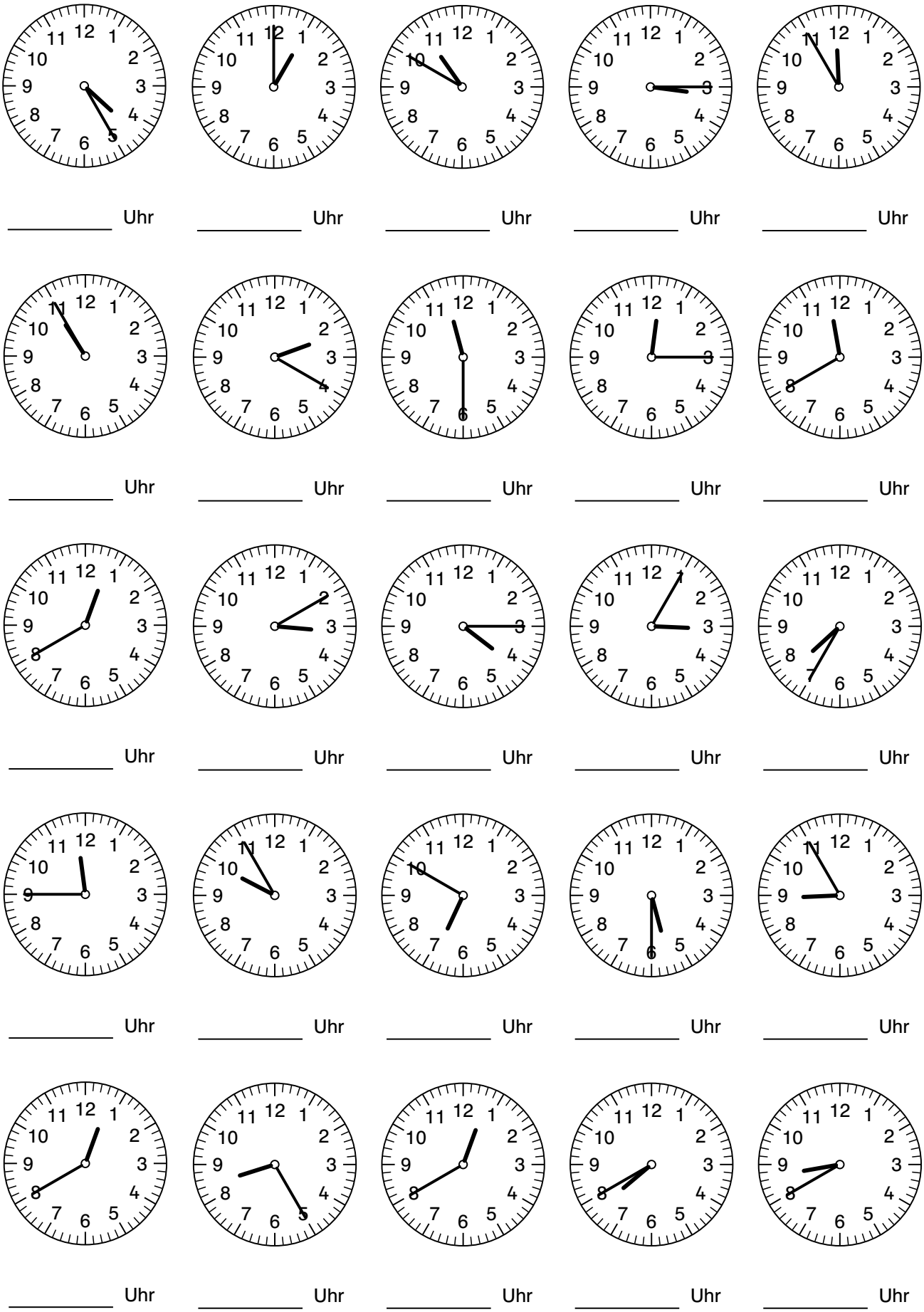

_____ Uhr _____ Uhr _____ Uhr _____ Uhr _____ Uhr

_____ Uhr _____ Uhr _____ Uhr _____ Uhr _____ Uhr

_____ Uhr _____ Uhr _____ Uhr _____ Uhr _____ Uhr

_____ Uhr _____ Uhr _____ Uhr _____ Uhr _____ Uhr

_____ Uhr _____ Uhr _____ Uhr _____ Uhr _____ Uhr

1 Tag = 24 Stunden

Tag	1	2	3	4	5	6	7	8	9	10
h										

1 Stunde = 60 Minuten

h	1	2	3	4	5	6	7	8	9	10
min										

1 Woche = 7 Tage

Woche	1	2	3	4	5	6	7	8	9	10
Tage										

1 Minute = 60 Sekunden

min	1	2	3	4	5	6	7	8	9	10
s										

Wie viel fehlt bis zur vollen Stunde?

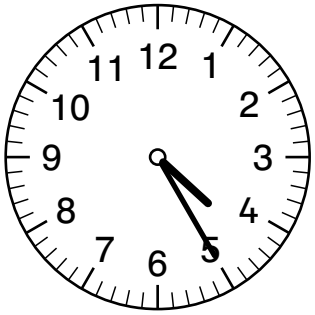

_____ Uhr

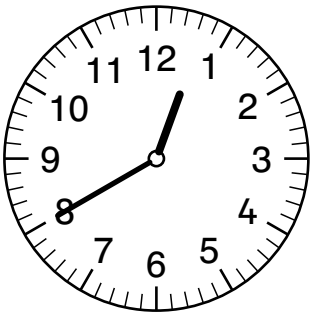

_____ Uhr

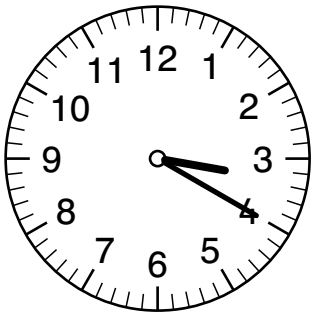

_____ Uhr

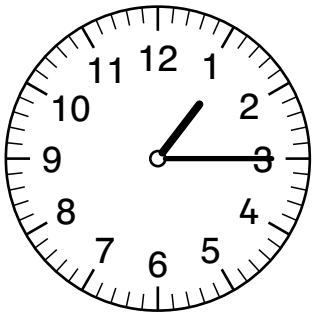

_____ Uhr

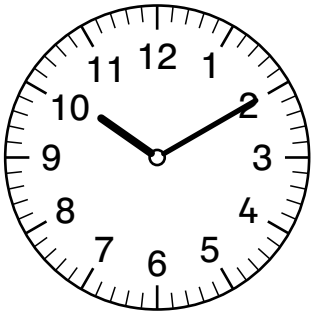

_____ Uhr

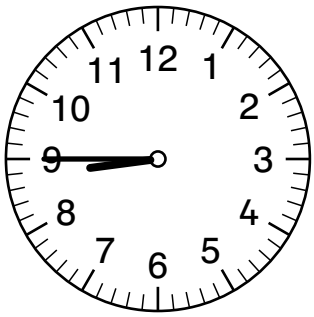

_____ Uhr

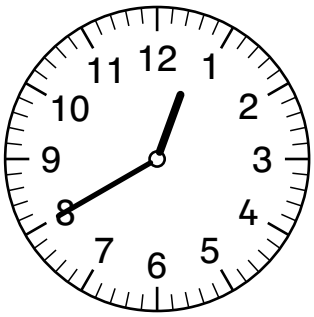

_____ Uhr

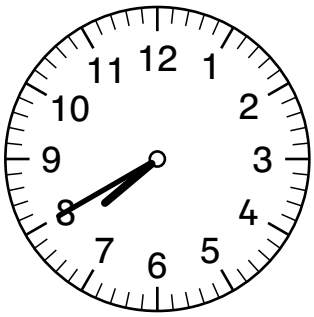

_____ Uhr

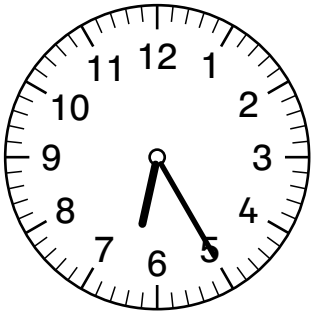

_____ Uhr

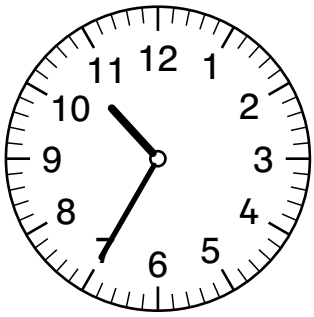

_____ Uhr

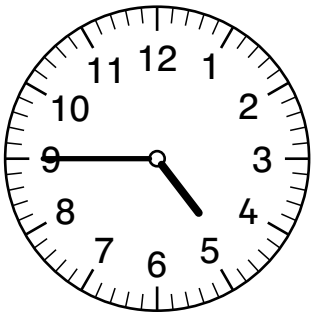

_____ Uhr

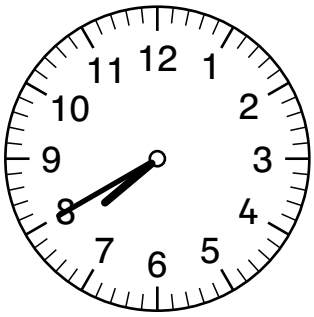

_____ Uhr

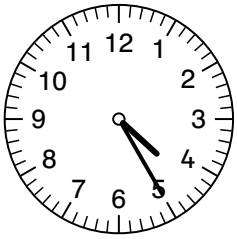

4:25 Uhr

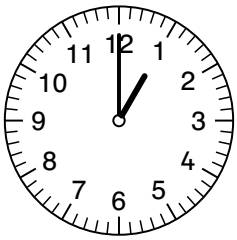

1:00 Uhr

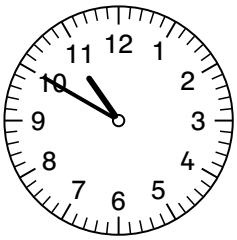

22:50 Uhr

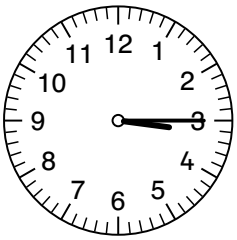

15:15 Uhr

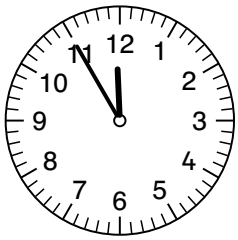

11:55 Uhr

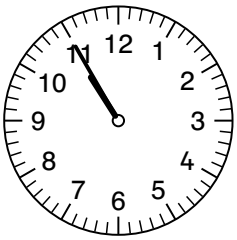

10:55 Uhr

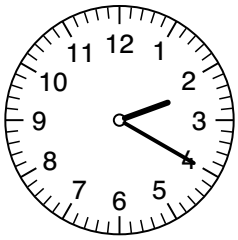

14:20 Uhr

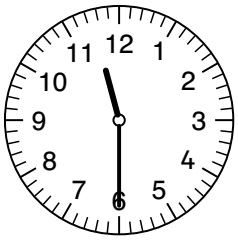

23:30 Uhr

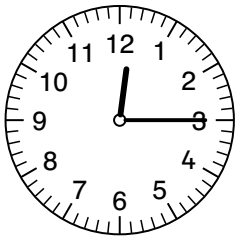

12:15 Uhr

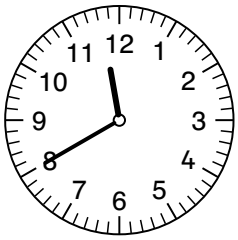

11:40 Uhr

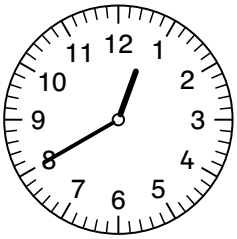

0:40 Uhr

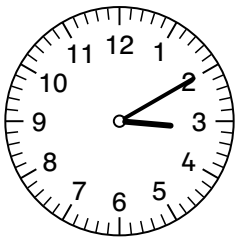

15:10 Uhr

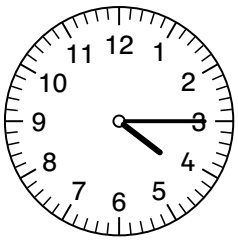

16:15 Uhr

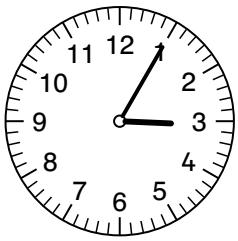

3:05 Uhr

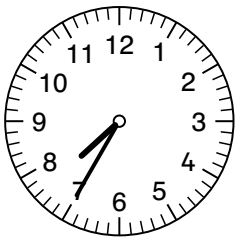

7:35 Uhr

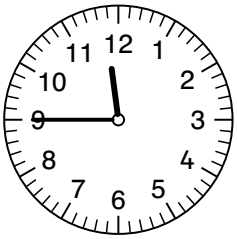

11:45 Uhr

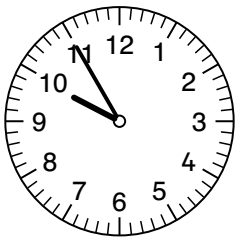

21:55 Uhr

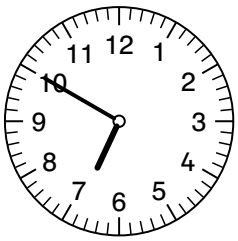

18:50 Uhr

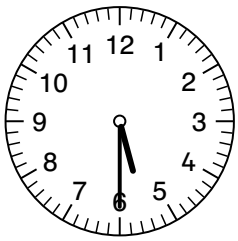

17:30 Uhr

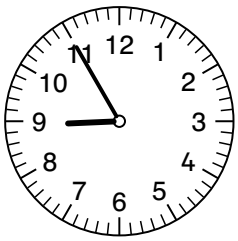

8:55 Uhr

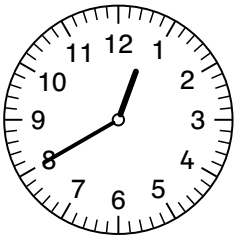

12:40 Uhr

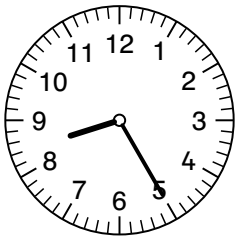

8:25 Uhr

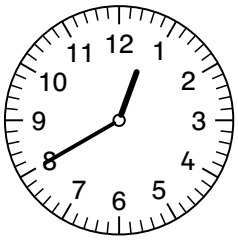

0:40 Uhr

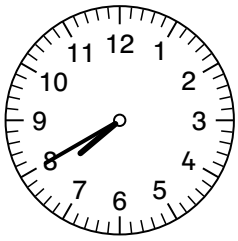

7:40 Uhr

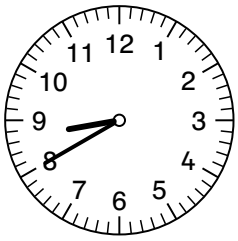

8:40 Uhr

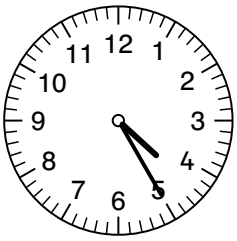

4:25 Uhr

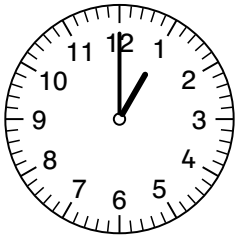

1:00 Uhr

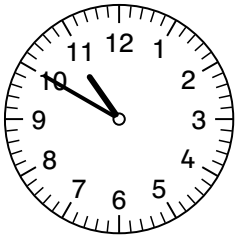

22:50 Uhr

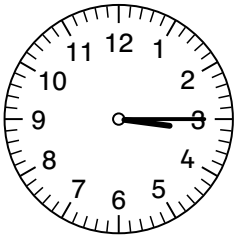

15:15 Uhr

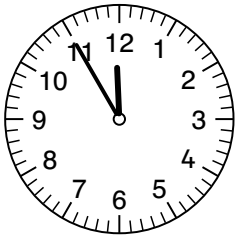

11:55 Uhr

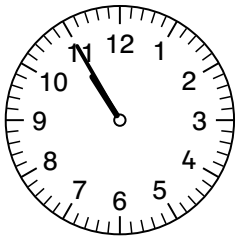

10:55 Uhr

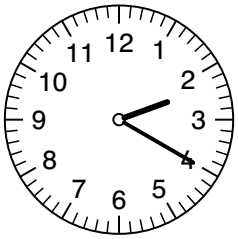

14:20 Uhr

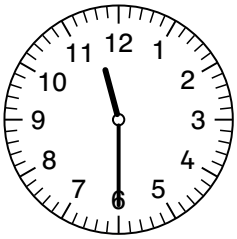

23:30 Uhr

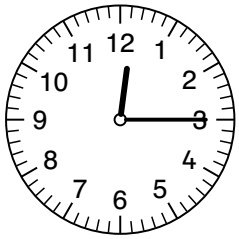

12:15 Uhr

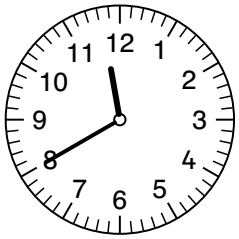

11:40 Uhr

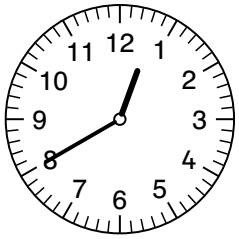

0:40 Uhr

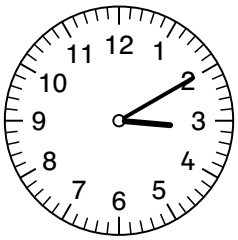

15:10 Uhr

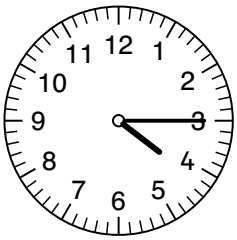

16:15 Uhr

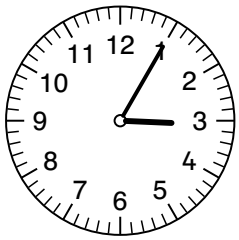

3:05 Uhr

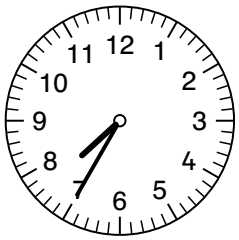

7:35 Uhr

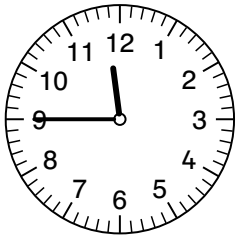

11:45 Uhr

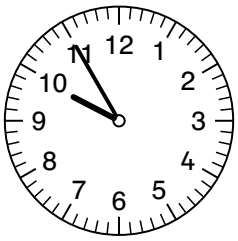

21:55 Uhr

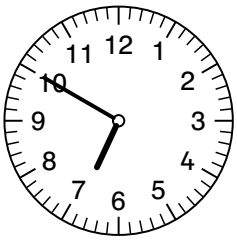

18:50 Uhr

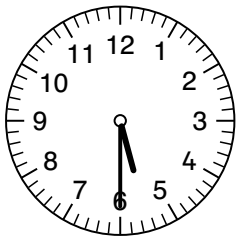

17:30 Uhr

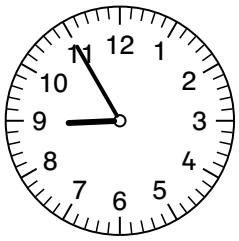

8:55 Uhr

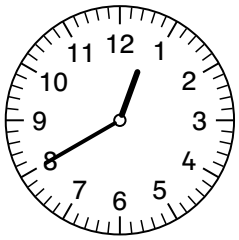

12:40 Uhr

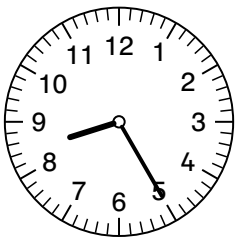

8:25 Uhr

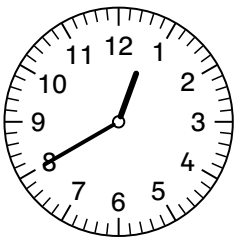

0:40 Uhr

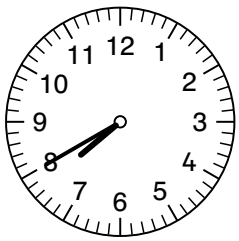

7:40 Uhr

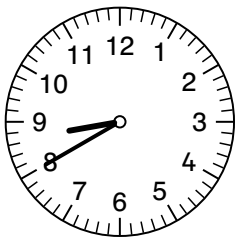

8:40 Uhr

1 Tag = 24 Stunden

Tag	1	2	3	4	5	6	7	8	9	10
h										

1 Stunde = 60 Minuten

h	1	2	3	4	5	6	7	8	9	10
min										

1 Woche = 7 Tage

Woche	1	2	3	4	5	6	7	8	9	10
Tage										

1 Minute = 60 Sekunden

min	1	2	3	4	5	6	7	8	9	10
s										

Wie viel fehlt bis zur vollen Stunde?

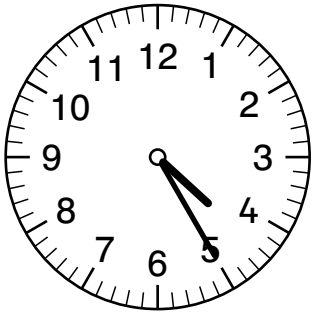

_____ Uhr

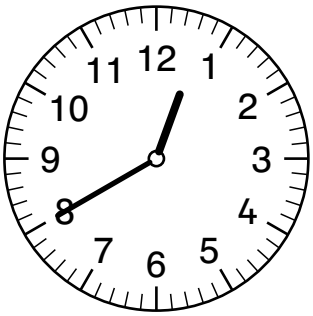

_____ Uhr

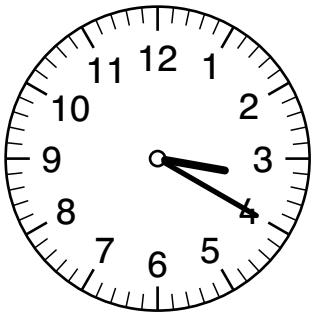

_____ Uhr

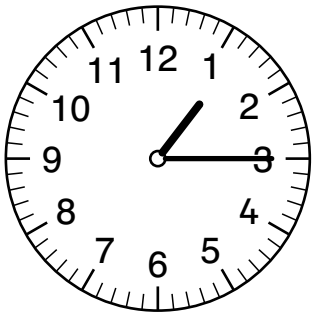

_____ Uhr

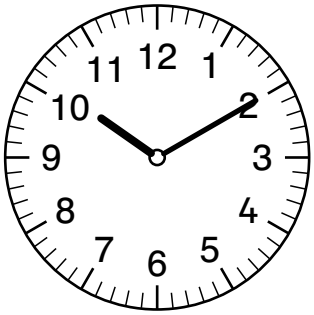

_____ Uhr

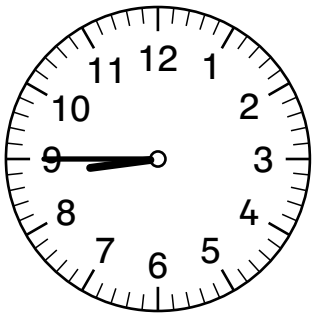

_____ Uhr

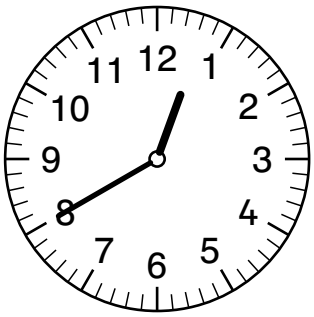

_____ Uhr

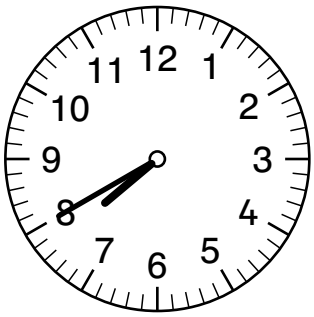

_____ Uhr

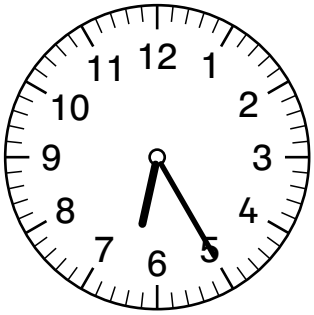

_____ Uhr

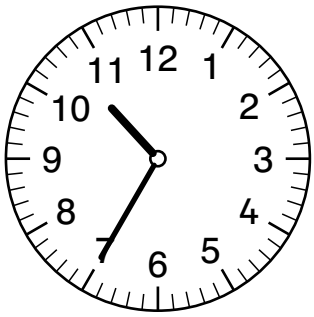

_____ Uhr

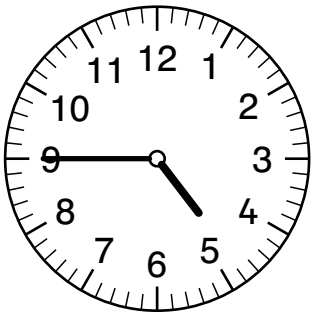

_____ Uhr

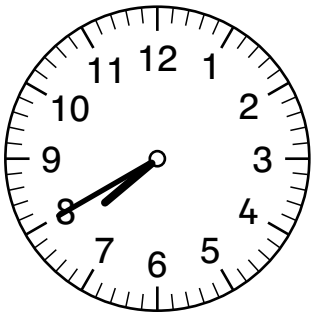

_____ Uhr